# Valentine Clip Cards

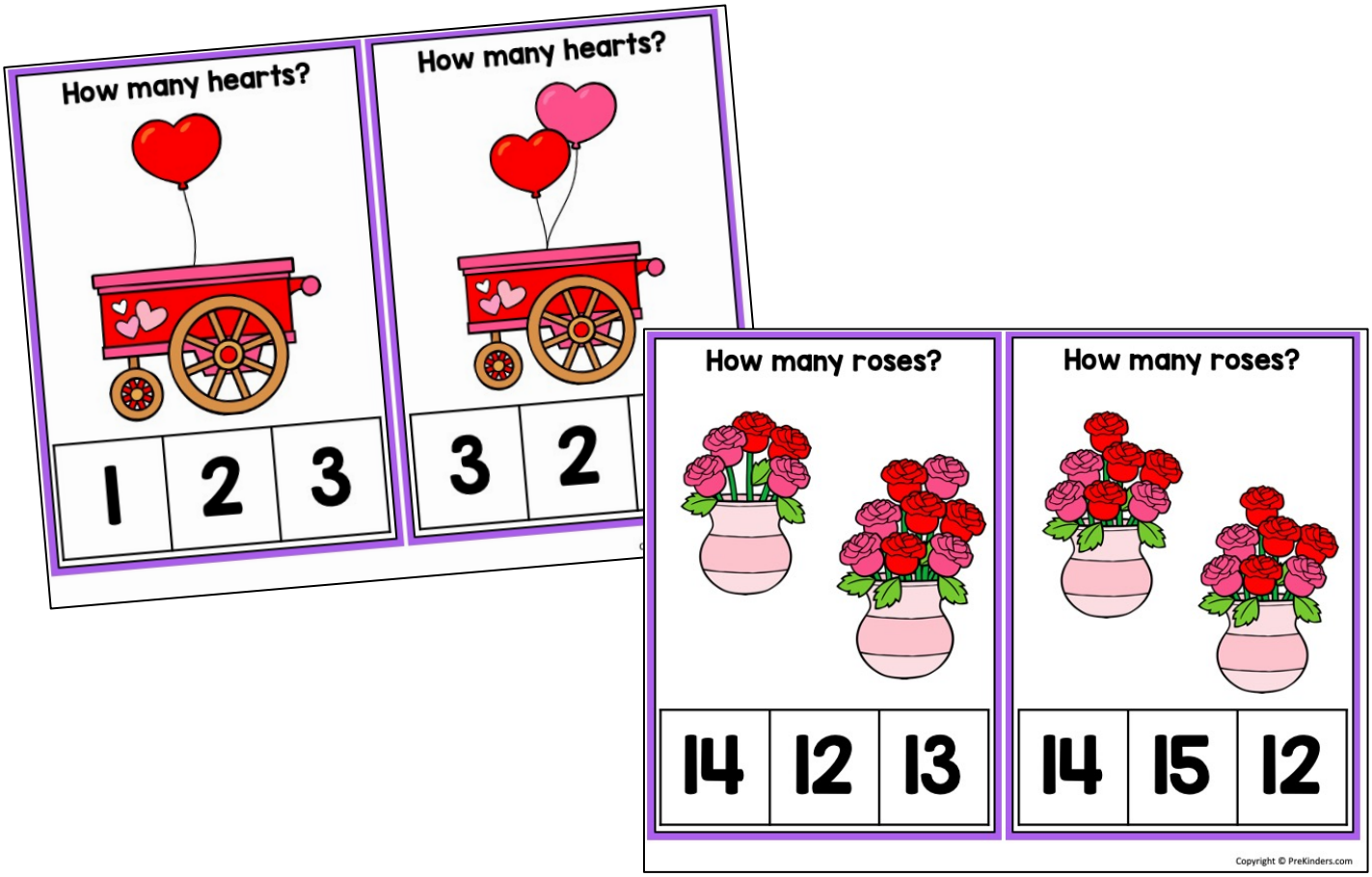


Get more Valentine activities here:
https://www.prekinders.com/valentines-theme/

I hope you enjoy this free resource from prekinders.com!

Visit the site! Get freebies!

**Please enjoy this FREE resource. By downloading this resource, you are agreeing to the terms listed below.**

## COPYRIGHT INFO

**Copyright © 2022 Karen Cox | PreKinders.com**
**All rights reserved by author.**
**Permission to copy for classroom use.**

You may NOT sell this document in any form.
Uploading this document to school district websites, Facebook Groups, any online or electronic sharing services, or any website or app is illegal. Do not use on Outschool.
No derivative works. If you change anything in this packet, you may not sell or upload the derivative work as your own.

**Read full terms of use here: http://prekinders.com/terms-of-use**

Placing any part of this file online in any form is a violation of the Digital Millenium Copyright Act (DMCA).

***The unauthorized reproduction or distribution of a copyrighted work is illegal.***

## CONTACT INFO

**Karen Cox**
Email: karen@prekinders.com

Website: www.prekinders.com

Feel free to contact me if you have any questions.

## GRAPHICS CREDITS

LittleRed's CLIP ART
TPT Shop: LittleRed

**Fonts by Kimberly Geswein**

## PRINTING HELP

Find Printing Tutorials here: http://www.prekinders.com/printing-help/
**Most issues can be resolved by updating Adobe Acrobat Reader on your computer.**
When you only want to print one page, go to that page, put your cursor on that page, click CTRL-P, and select "current page". If you want to print just certain pages, but not others, click CTRL-P and type in the page numbers you want.

## How many hearts?

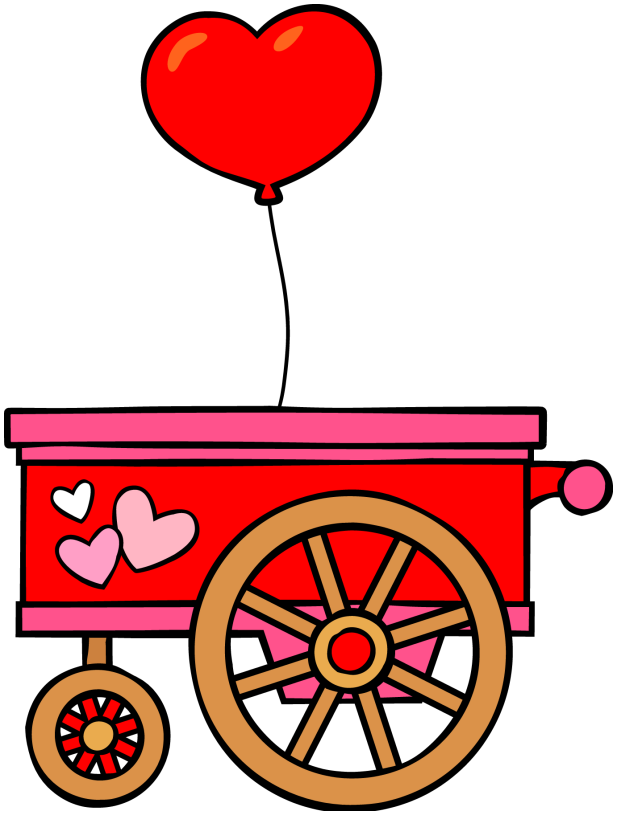

| | | |
|---|---|---|
| 1 | 2 | 3 |

## How many hearts?

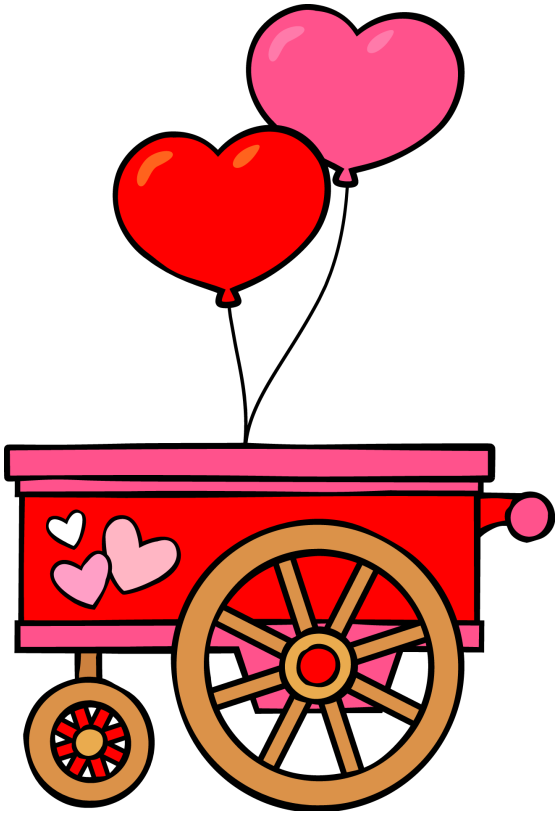

| | | |
|---|---|---|
| 3 | 2 | 1 |

Copyright © PreKinders.com

## How many hearts?

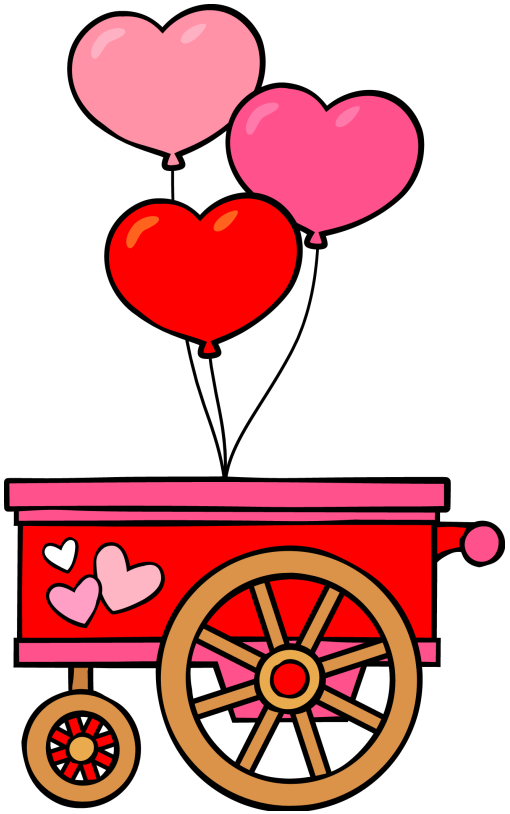

| | | |
|---|---|---|
| 4 | 2 | 3 |

## How many hearts?

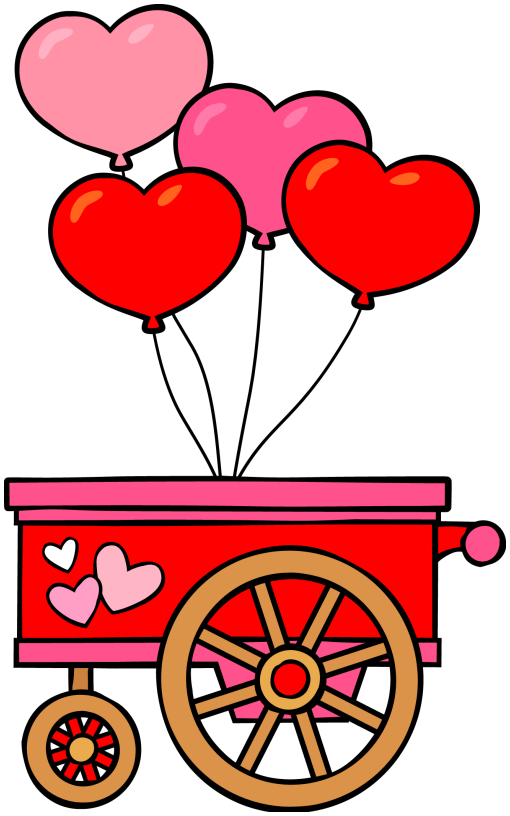

| | | |
|---|---|---|
| 3 | 5 | 4 |

Copyright © PreKinders.com

## How many hearts?

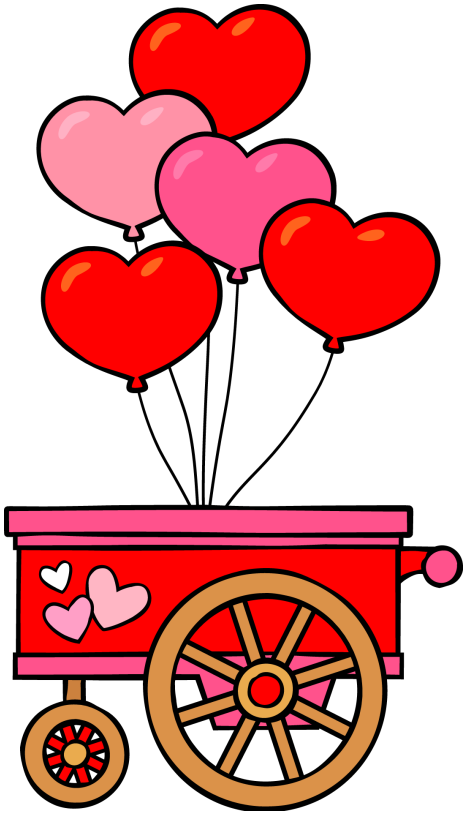

| | | |
|---|---|---|
| 5 | 6 | 4 |

## How many hearts?

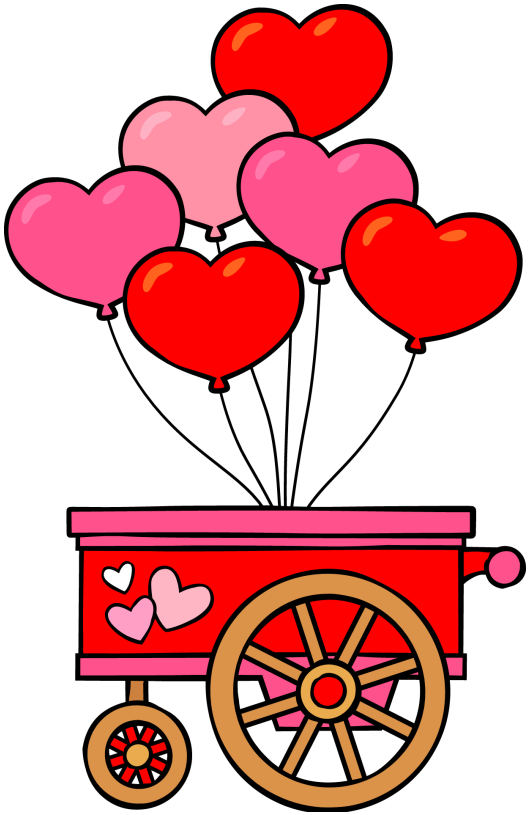

| | | |
|---|---|---|
| 7 | 6 | 5 |

Copyright © PreKinders.com

## How many hearts?

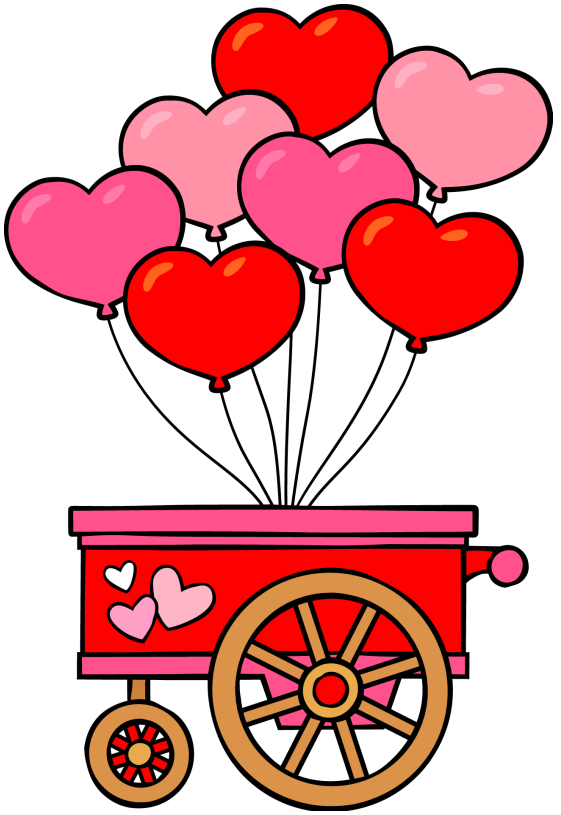

| | | |
|---|---|---|
| 8 | 7 | 6 |

## How many hearts?

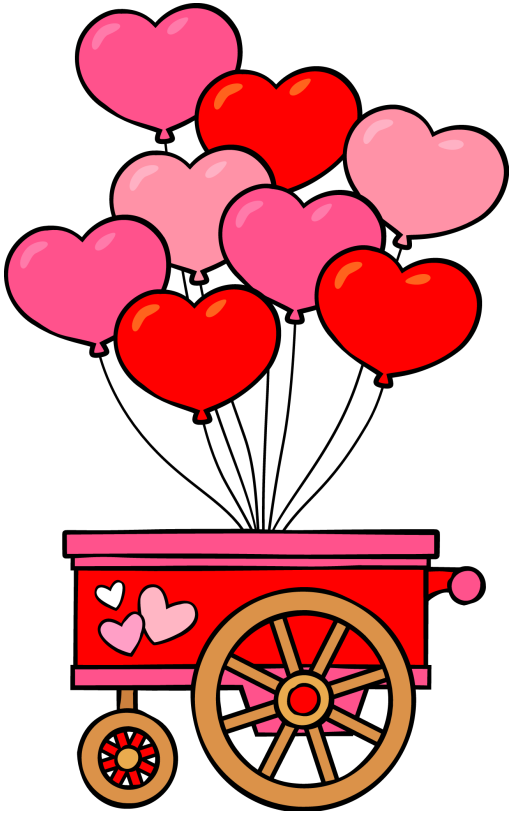

| | | |
|---|---|---|
| 9 | 10 | 8 |

Copyright © PreKinders.com

# How many hearts?

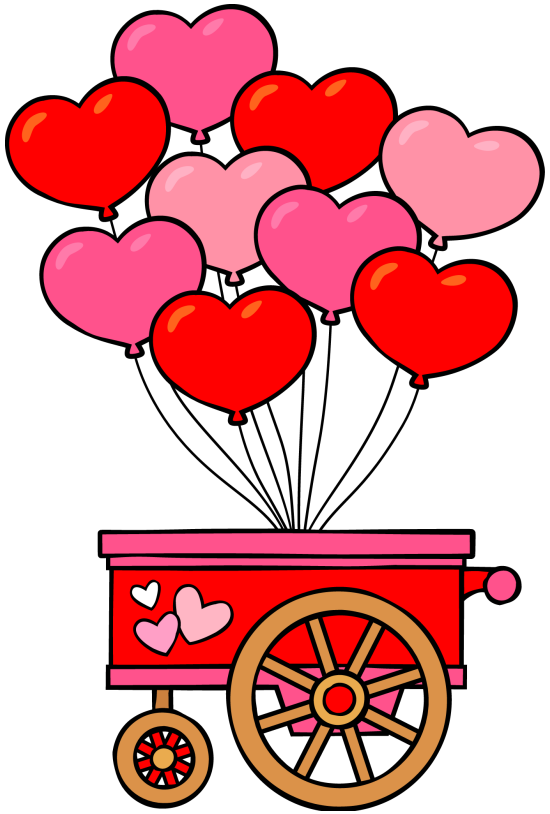

| | | |
|---|---|---|
| 9 | 10 | 8 |


# How many hearts?


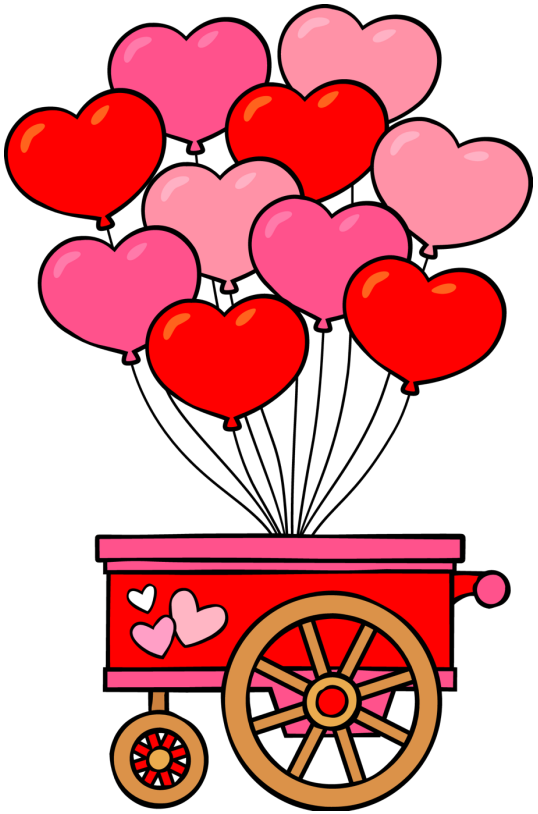


| | | |
|---|---|---|
| 9 | 10 | 8 |


Copyright © PreKinders.com

## How many roses?

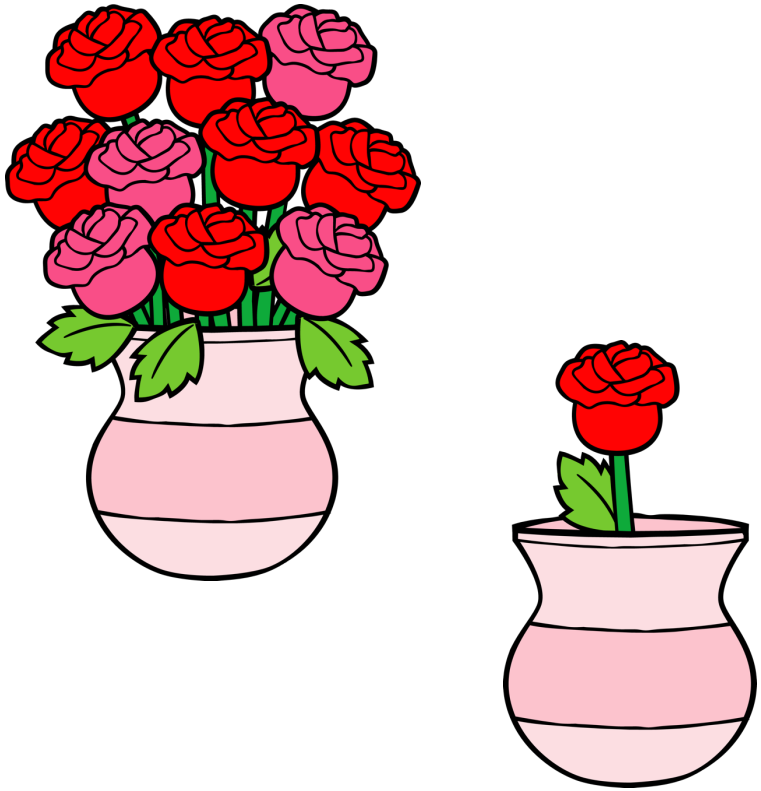

| | | |
|---|---|---|
| 10 | 11 | 8 |

## How many roses?

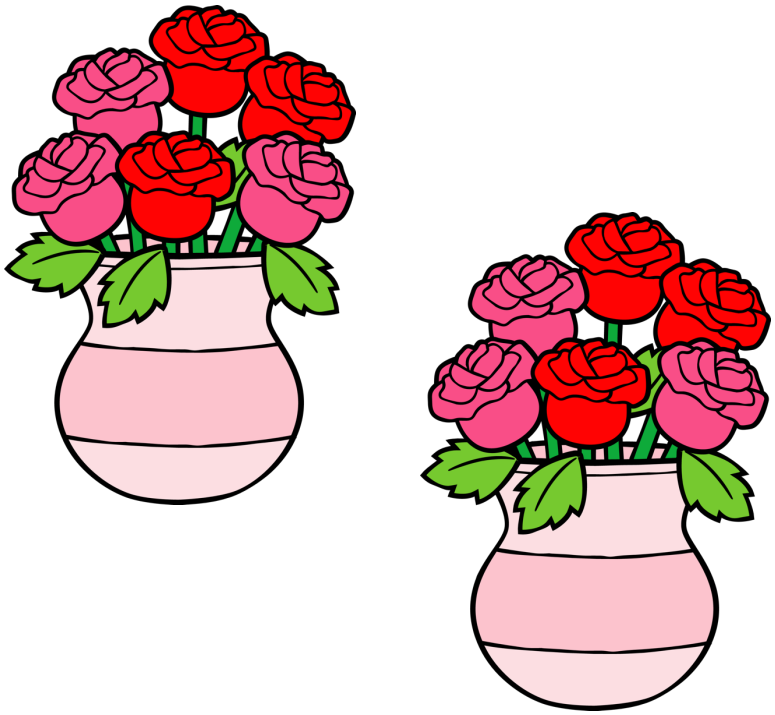

| | | |
|---|---|---|
| 12 | 10 | 11 |

Copyright © PreKinders.com

## How many roses?

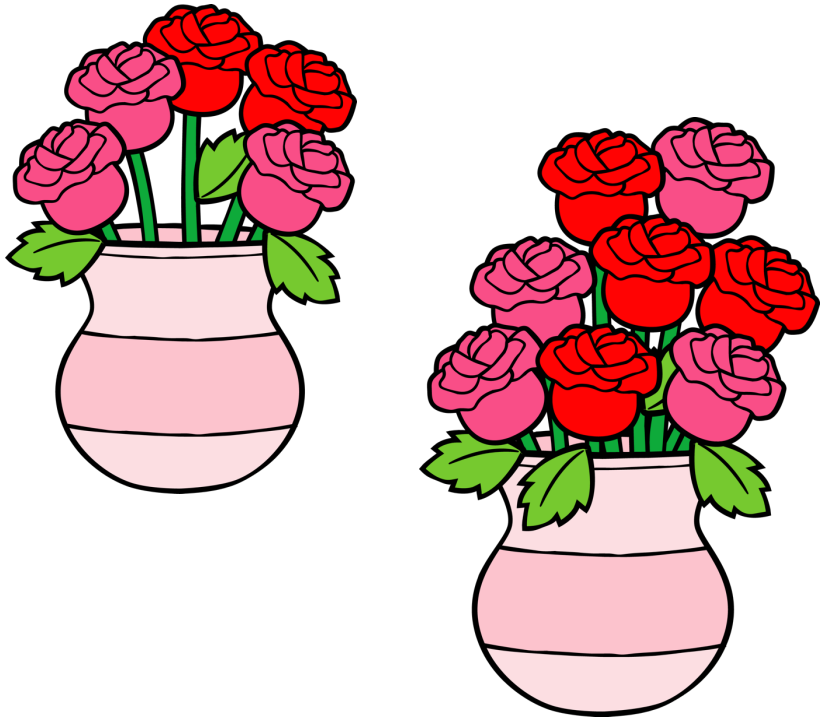

| | | |
|---|---|---|
| 14 | 12 | 13 |

## How many roses?

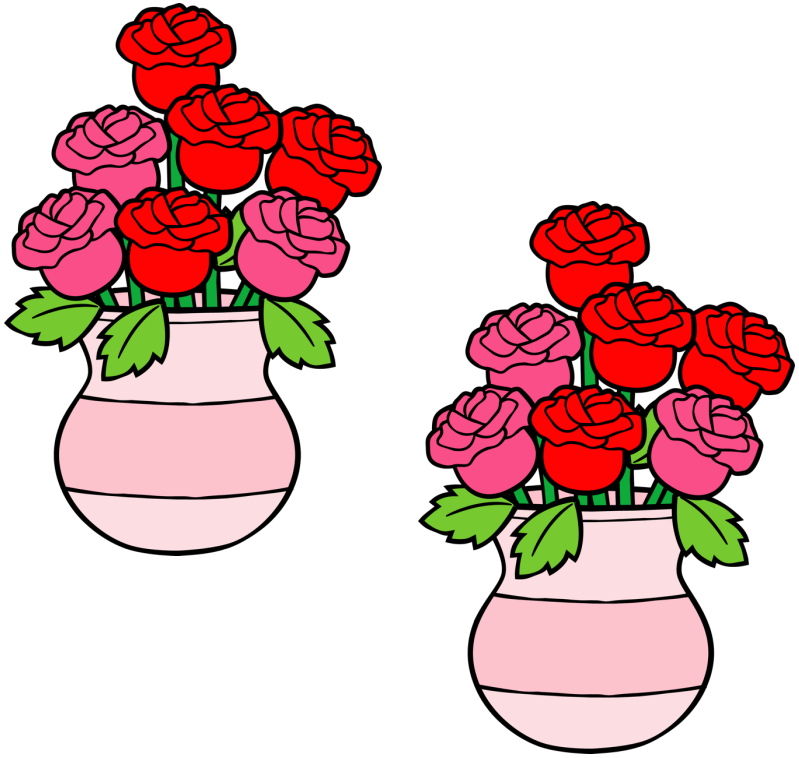

| | | |
|---|---|---|
| 14 | 15 | 12 |

Copyright © PreKinders.com

## How many roses?

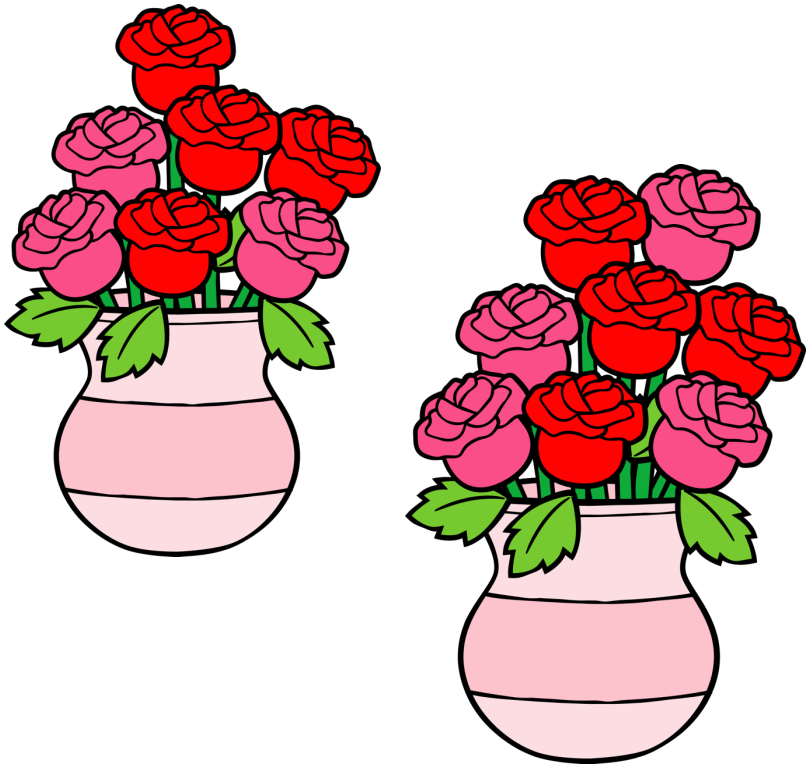

| | | |
|---|---|---|
| 14 | 15 | 16 |

## How many roses?

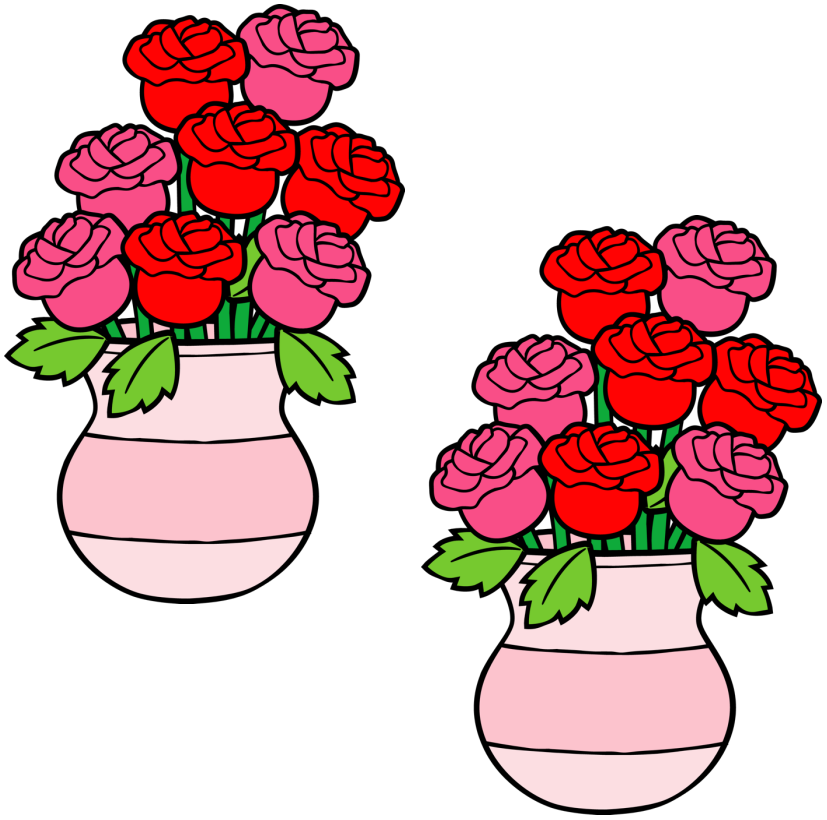

| | | |
|---|---|---|
| 17 | 15 | 16 |

Copyright © PreKinders.com

## How many roses?

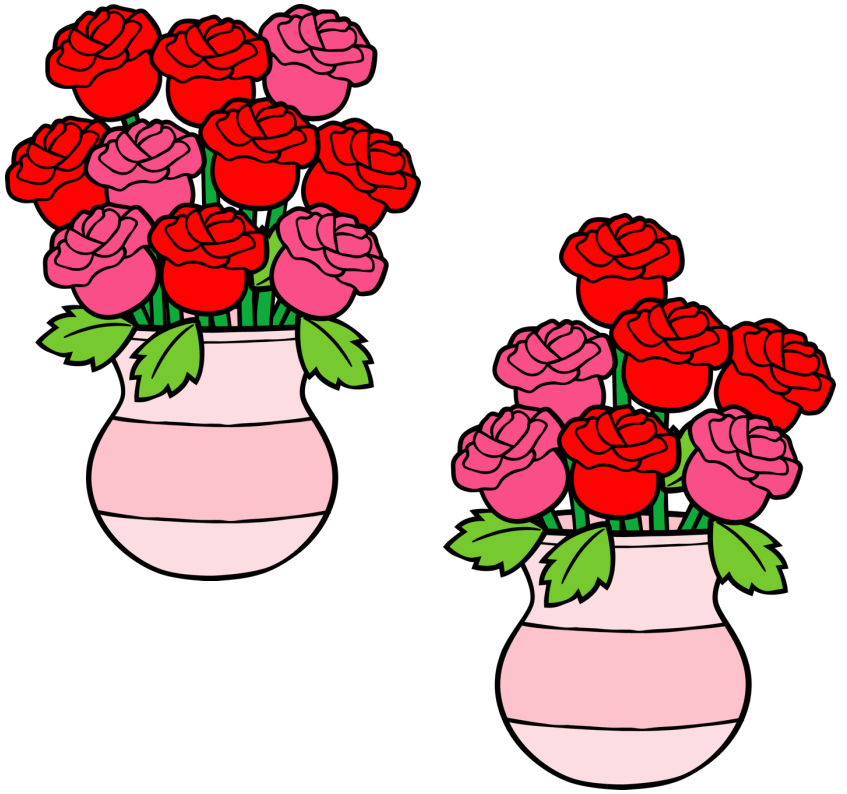

| | | |
|---|---|---|
| 18 | 16 | 17 |

## How many roses?

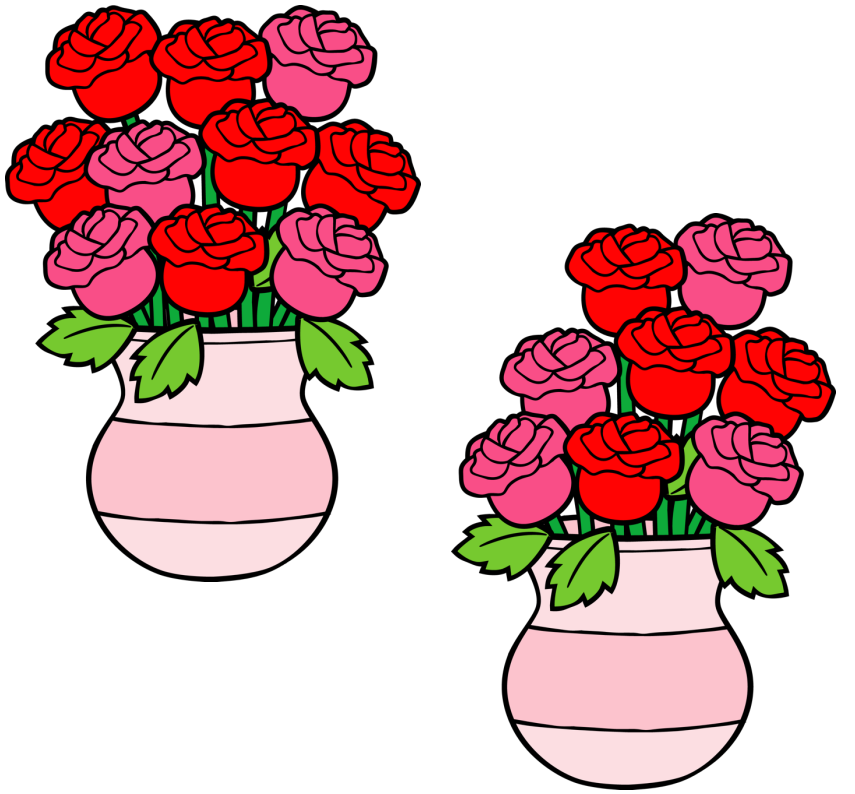

| | | |
|---|---|---|
| 20 | 18 | 19 |

Copyright © PreKinders.com

## How many roses?

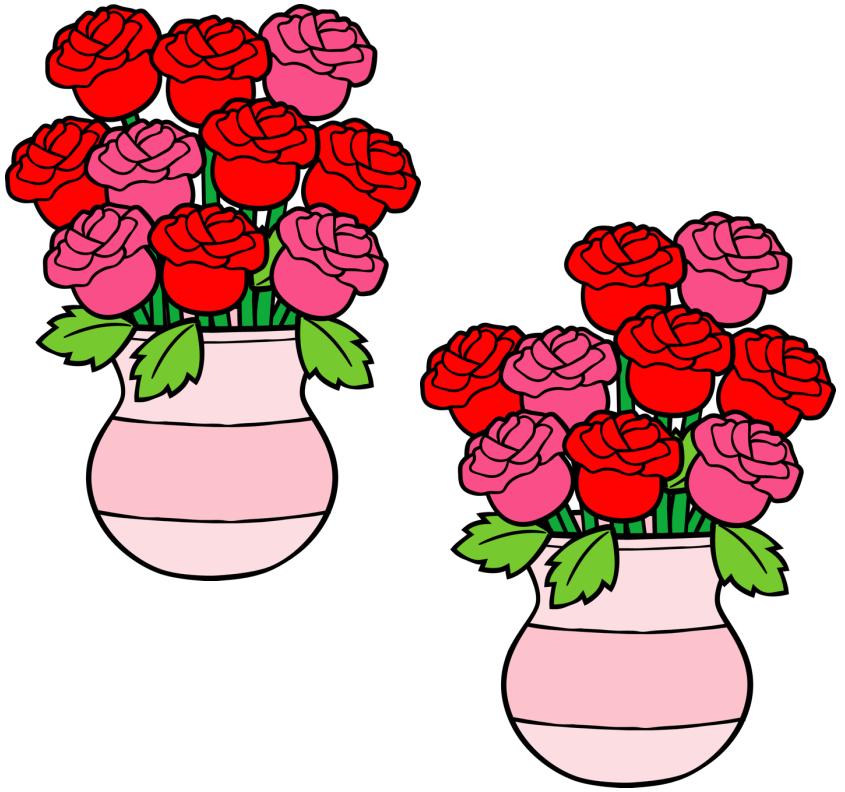

| | | |
|---|---|---|
| 19 | 20 | 18 |

## How many roses?

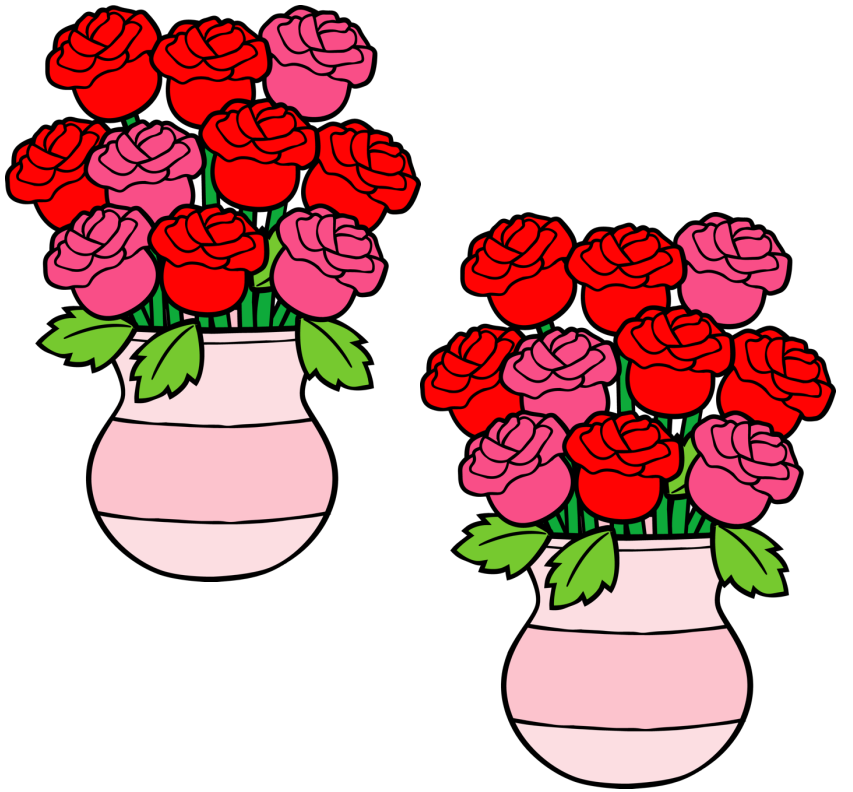

| | | |
|---|---|---|
| 18 | 19 | 20 |

Copyright © PreKinders.com